1

Name _____

1.

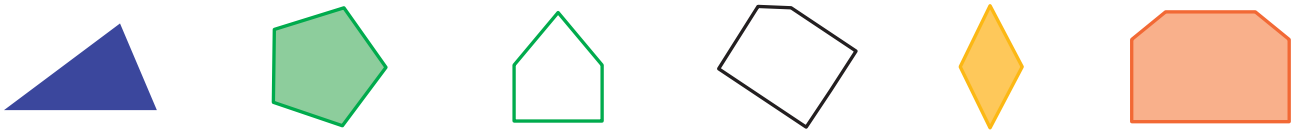

Circle the shapes with **5** sides.

2. Draw a shape with **3** sides.

3. Draw a shape with **4** sides.

Copyright © Great Minds PBC

REMEMBER

4.

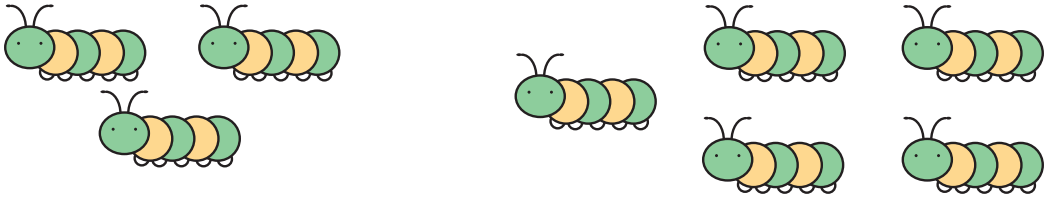

Count on from a part to add.

5.

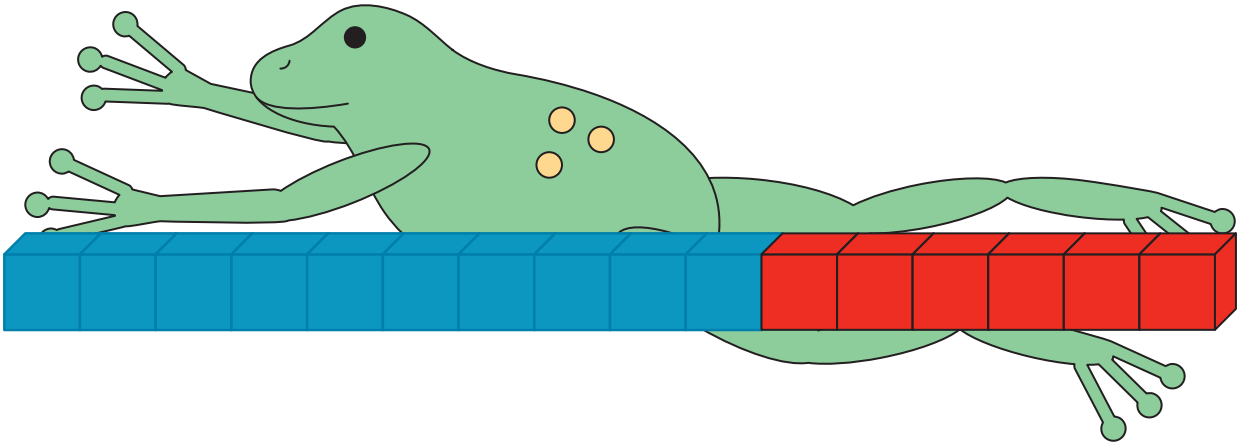

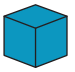

Write the length of the frog.

centimeters

Copyright © Great Minds PBC